Algebra 1 S1 Name: _____ Block: _____

Exponential Functions - Graphs

Complete each of the following parts for the four graphs below.

- Determine if the graph represent growth or decay.
- Determine the y-intercept and common ratio.
- Write the equation for the graph.

1.

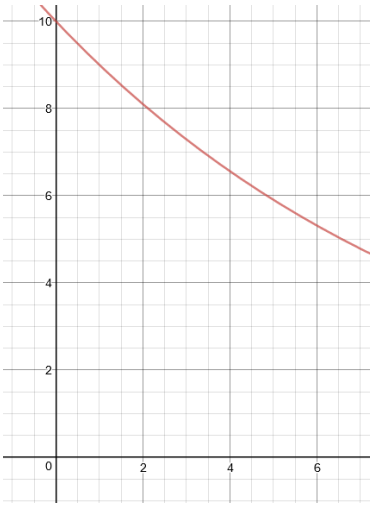

2.

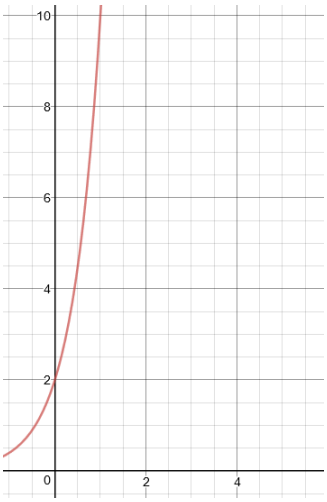

3.

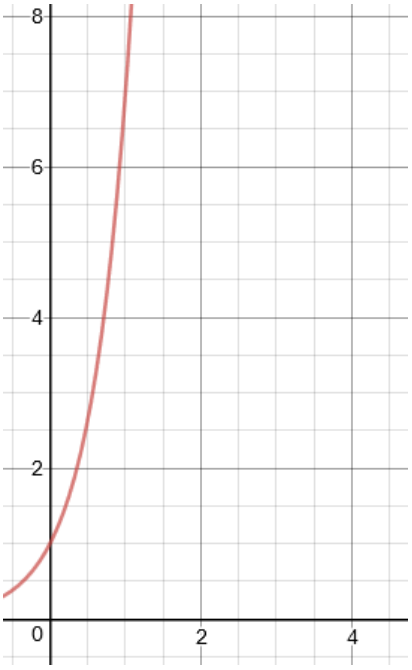

4.

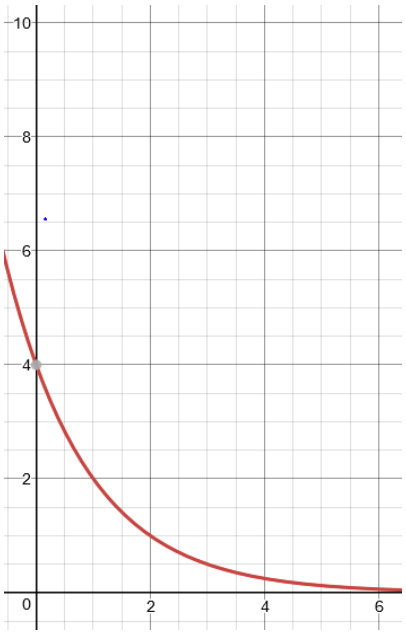