Directions: Graph each of the linear inequalities. When done, submit by scanning and upload to Canvas

Graphing Systems of Linear Inequalities - Practice

1.

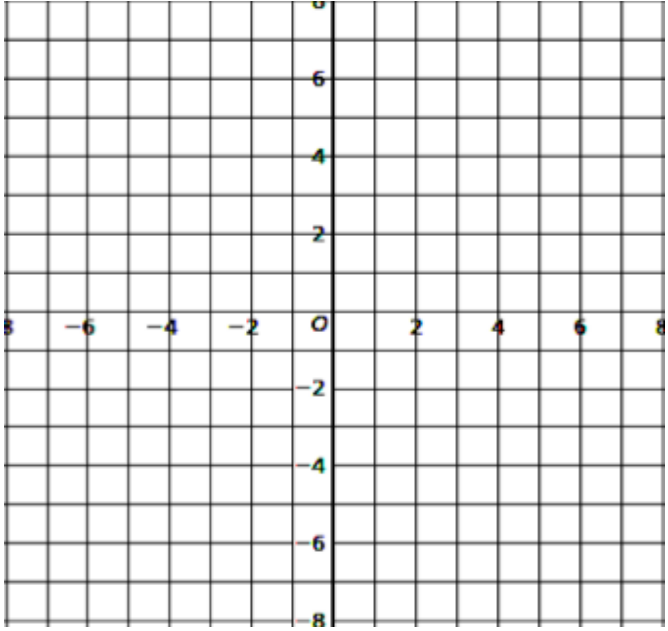

$y \leq -x - 2$
   $y \geq -5x + 2$

2.

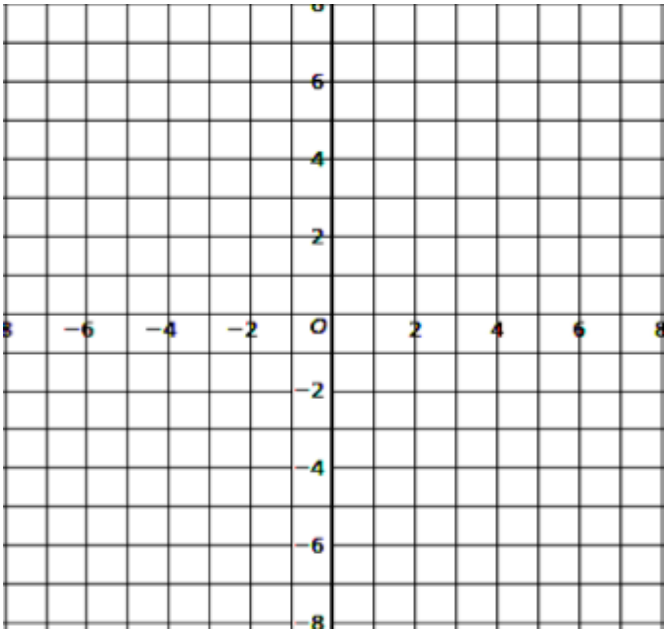

$3x + 2y \geq -2$
   $x + 2y \leq 2$

3.

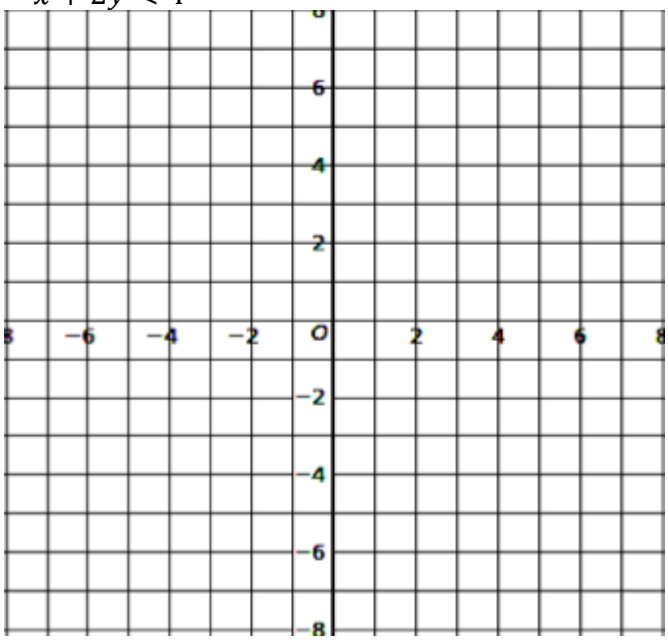

$y \leq -\frac{5}{2}x - 2$
   $x + 2y < 4$

4.

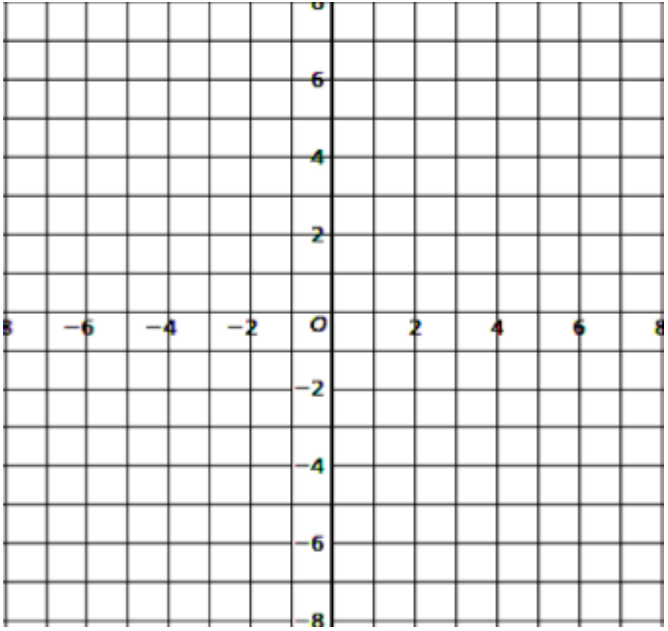

$y \geq \frac{2}{3}x + 3$
   $4x + 3y > -9$