Algebra 2 S2 Name:_____ Block:_____

RED PROBLEMS

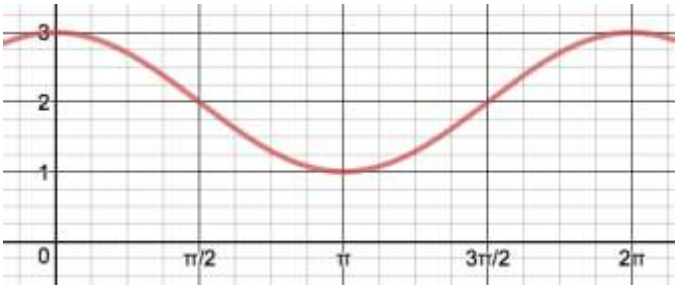

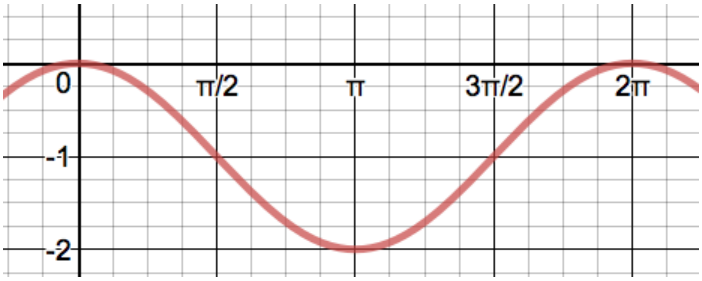

Write the equation for one graph.

SEE TEACHER TO CHECK YOUR ANSWERS NOW. Teacher:_____

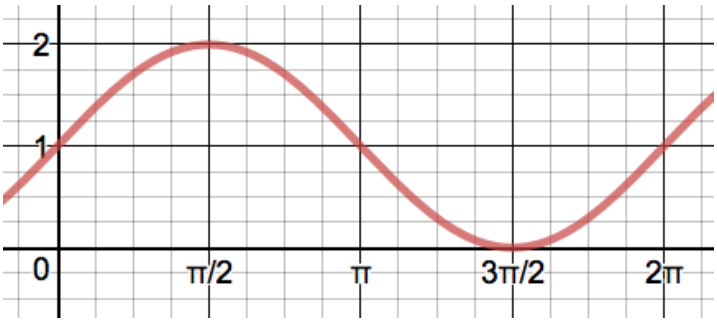

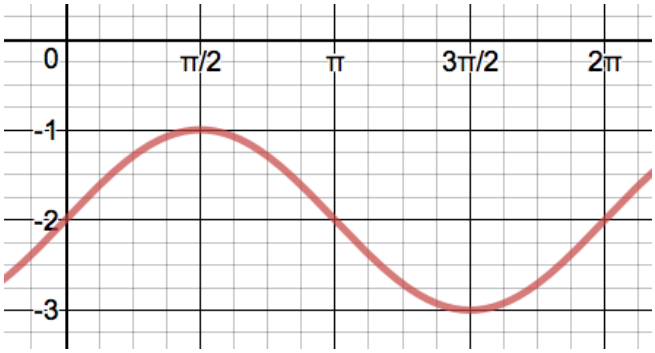

Write the equation for one graph.

SEE TEACHER TO CHECK YOUR ANSWERS NOW. Teacher:_____

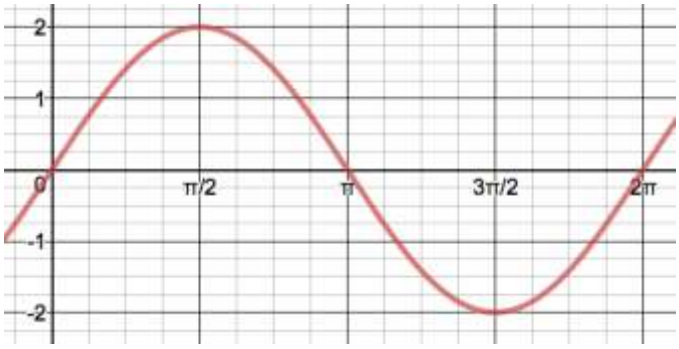

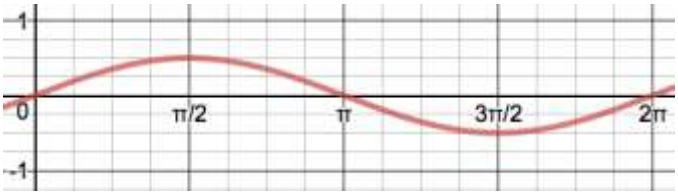

Write the equation for one graph.

SEE TEACHER TO CHECK YOUR ANSWERS NOW. Teacher:_____

Algebra 2 S2 Name:_____ Block:_____

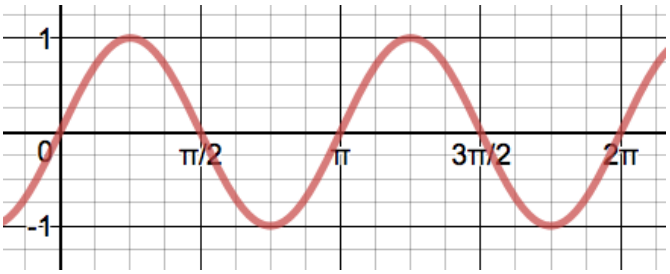

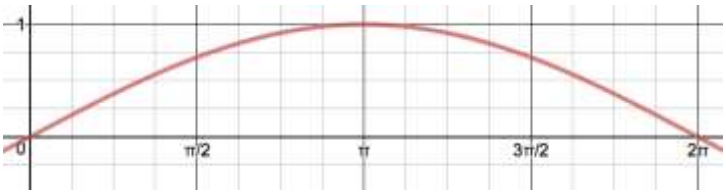

Write the equation for one graph.

SEE TEACHER TO CHECK YOUR ANSWERS NOW. Teacher:_____

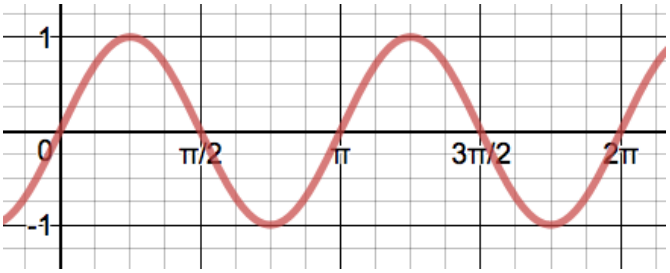

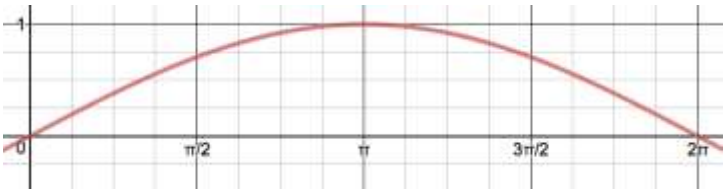

Write the equation for one graph.

SEE TEACHER TO CHECK YOUR ANSWERS NOW. Teacher:_____

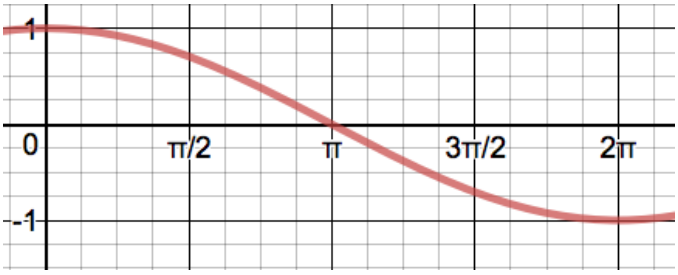

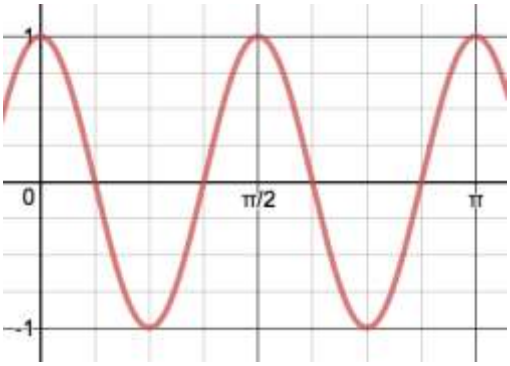

Write the equation for one graph.

SEE TEACHER TO CHECK YOUR ANSWERS NOW. Teacher:_____

Algebra 2 S2 Name:_____ Block:_____

YELLOW PROBLEMS

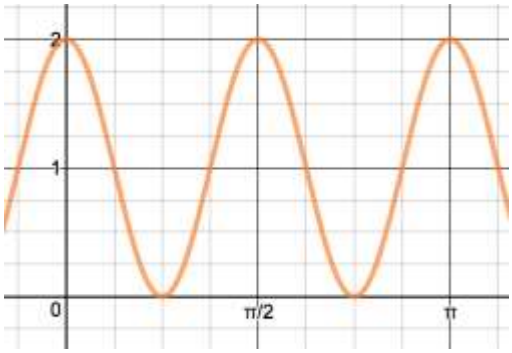

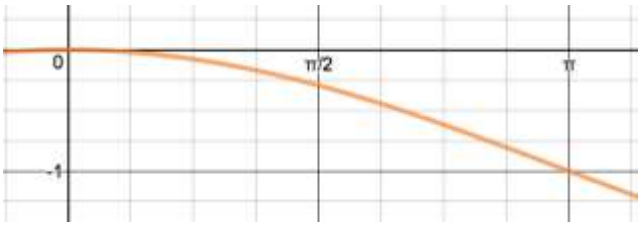

Write the equation for one graph.

SEE TEACHER TO CHECK YOUR ANSWERS NOW. Teacher:_____

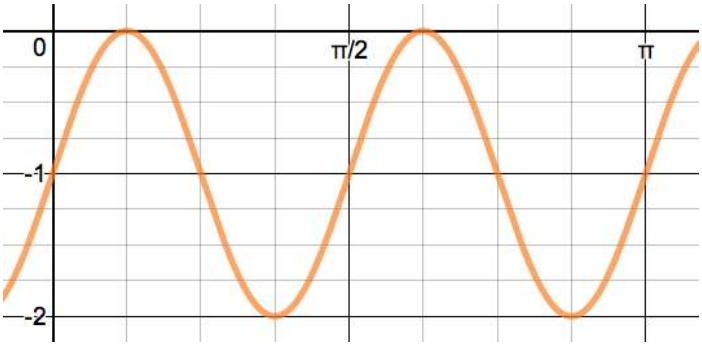

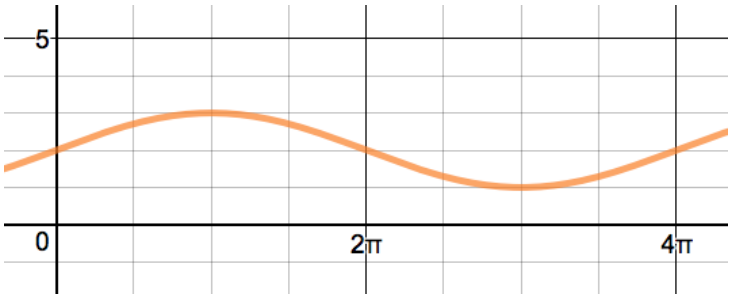

Write the equation for one graph.

SEE TEACHER TO CHECK YOUR ANSWERS NOW. Teacher:_____

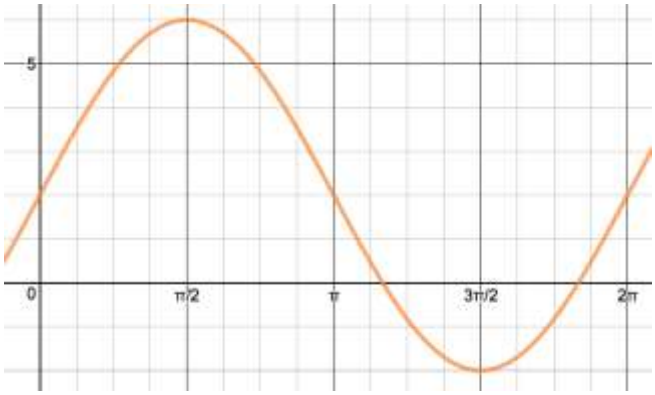

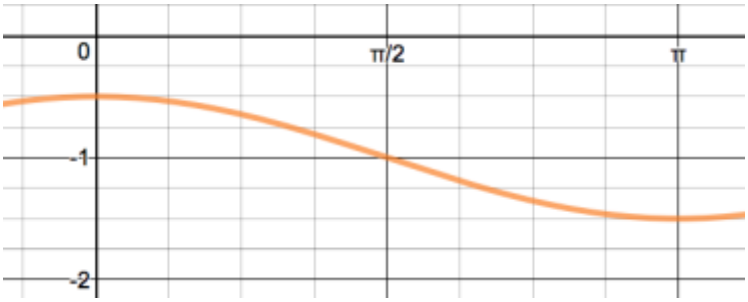

Write the equation for one graph.

SEE TEACHER TO CHECK YOUR ANSWERS NOW. Teacher:_____

Algebra 2 S2 Name:_____ Block:_____

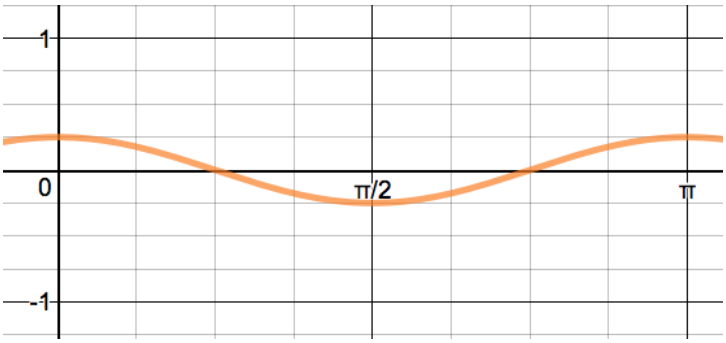

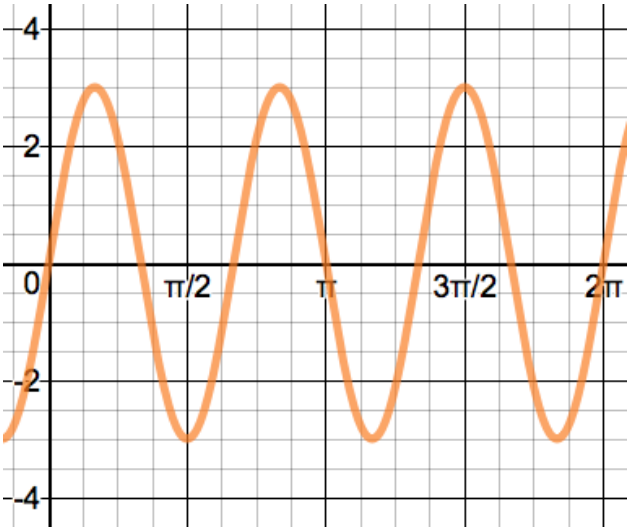

Write the equation for one graph.

SEE TEACHER TO CHECK YOUR ANSWERS NOW. Teacher:_____

Algebra 2 S2 Name:_____ Block:_____

GREEN PROBLEMS

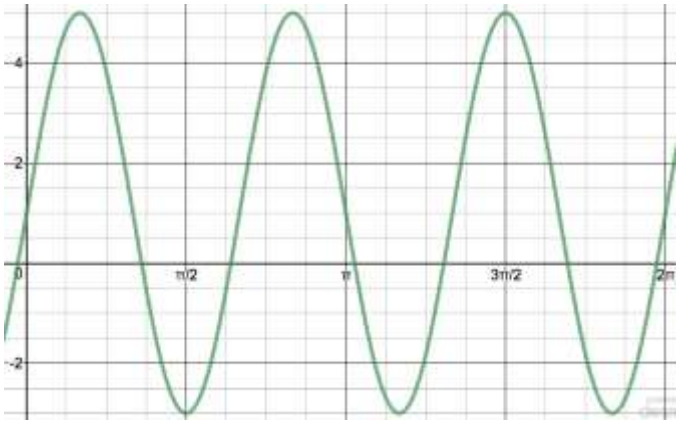

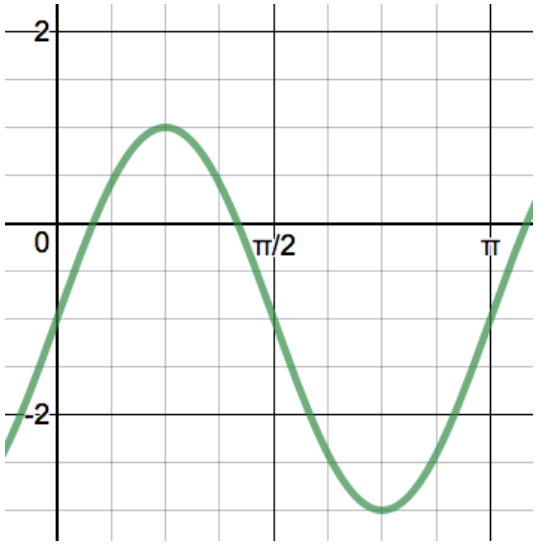

Write the equation for one graph.

SEE TEACHER TO CHECK YOUR ANSWERS NOW. Teacher:_____

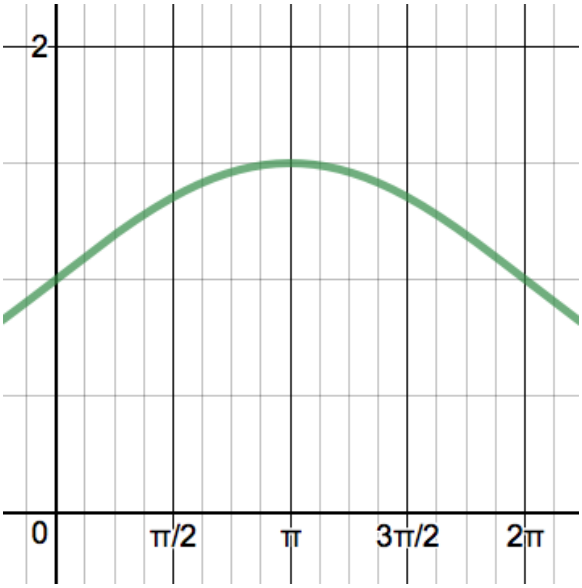

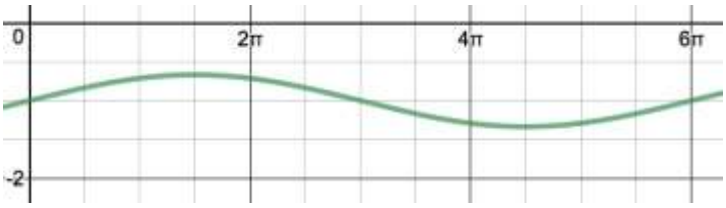

Write the equation for one graph.

SEE TEACHER TO CHECK YOUR ANSWERS NOW. Teacher:_____

Algebra 2 S2 Name:_____ Block:_____

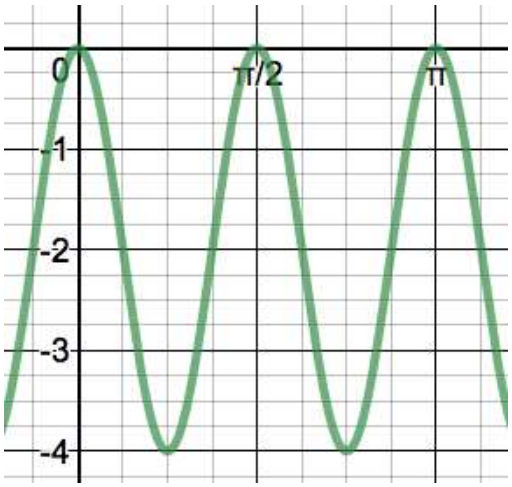

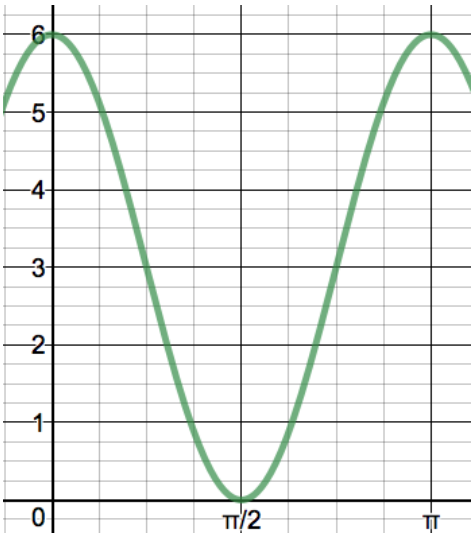

Write the equation for one graph.

SEE TEACHER TO CHECK YOUR ANSWERS NOW. Teacher:_____

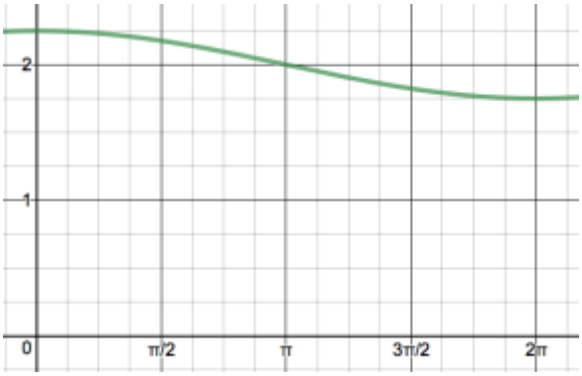

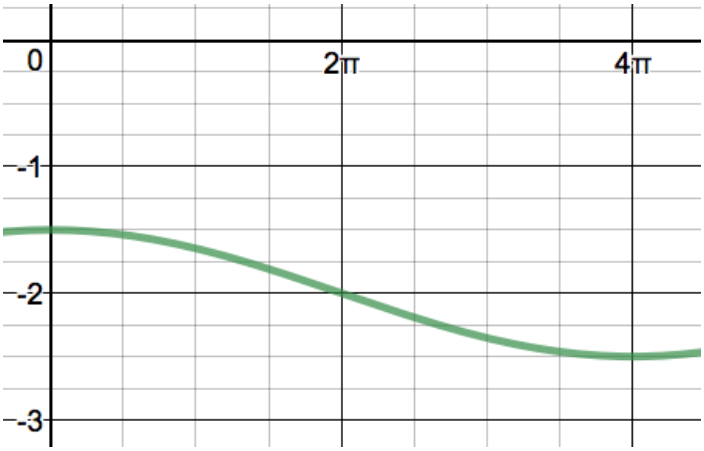

Write the equation for one graph.

SEE TEACHER TO CHECK YOUR ANSWERS NOW. Teacher:_____